Time: Hours

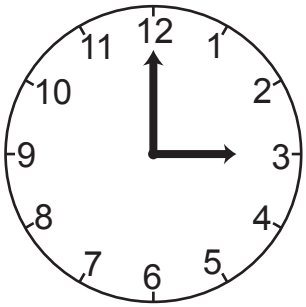

Identify the time on both clocks.

_____

3:00

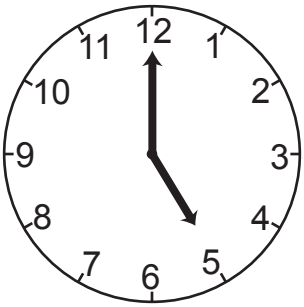

_____

5:00

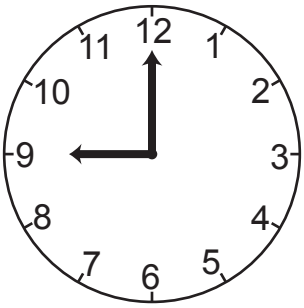

_____

9:00

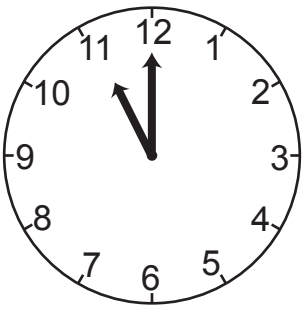

_____

11:00

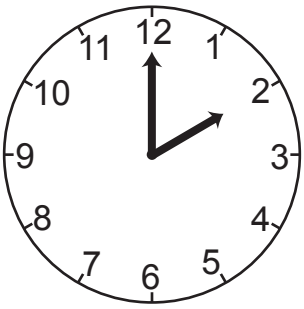

_____

2:00

Time: Hours

Identify the time on both clocks.

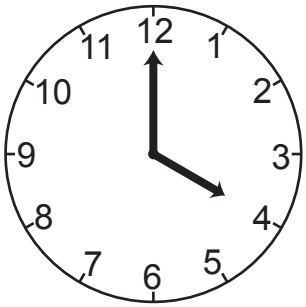

_____

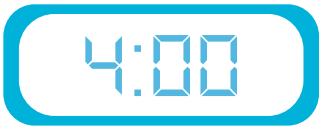

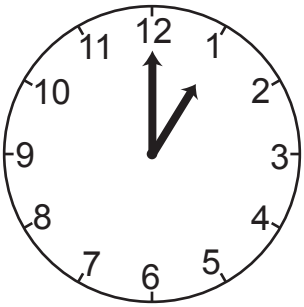

_____

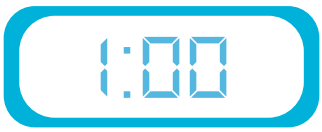

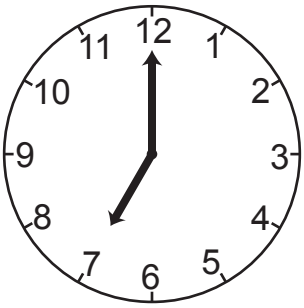

_____

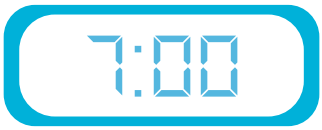

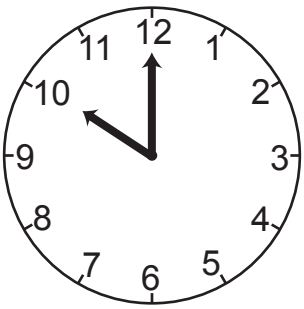

_____

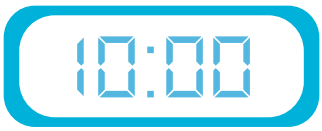

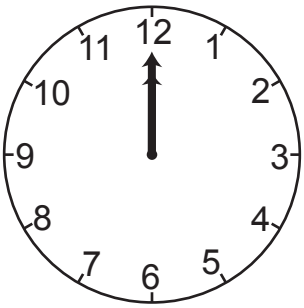

_____

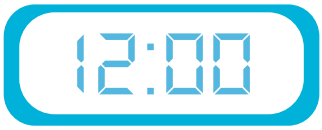