Adding Tens

Add the tens. Write the sums.

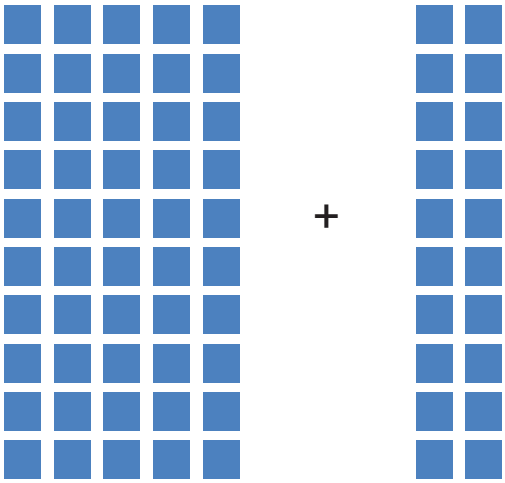

50 + 20 = _____

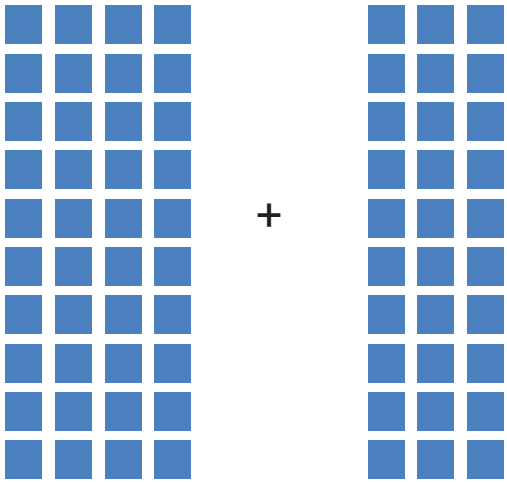

40 + 30 = _____

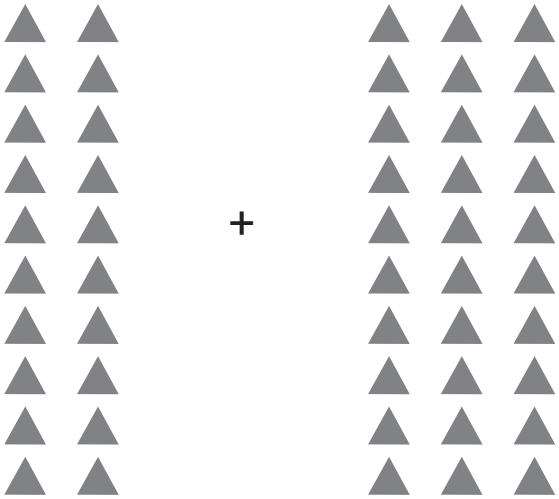

20 + 30 = _____

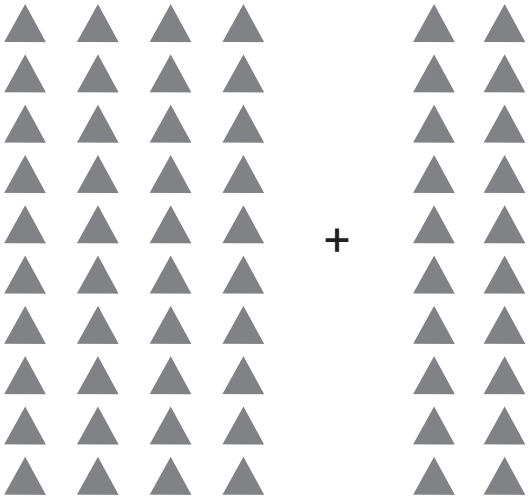

40 + 20 = _____

Adding Tens

Add the tens. Write the sums.

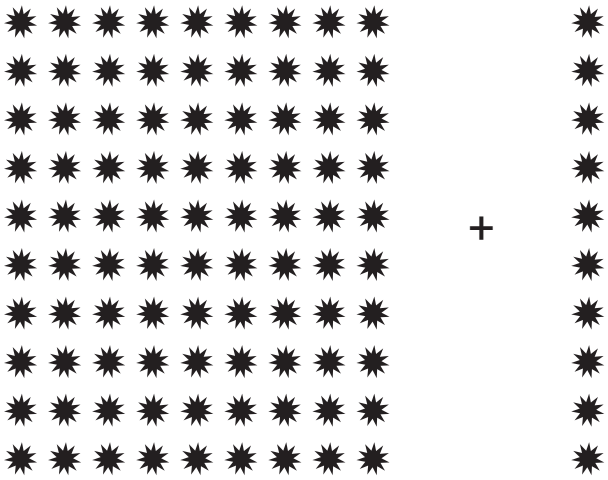

90 + 10 = _____

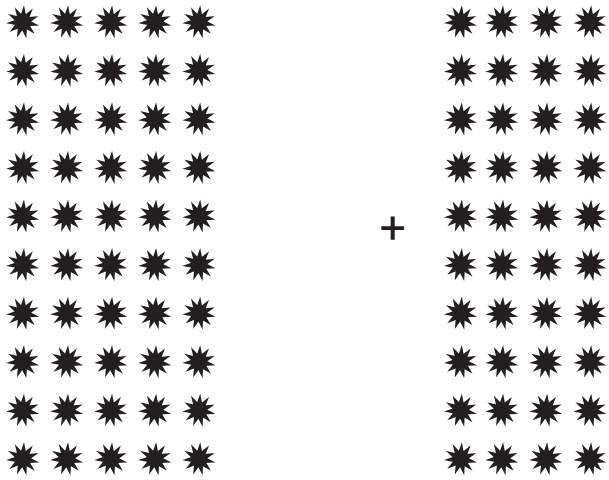

50 + 40 = _____

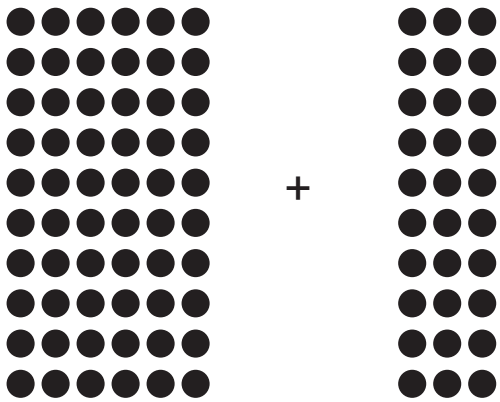

60 + 30 = _____

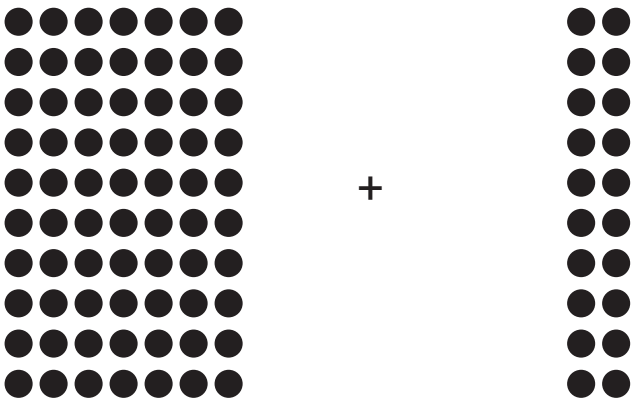

70 + 20 = _____

Adding Tens

Add the tens. Write the sums.

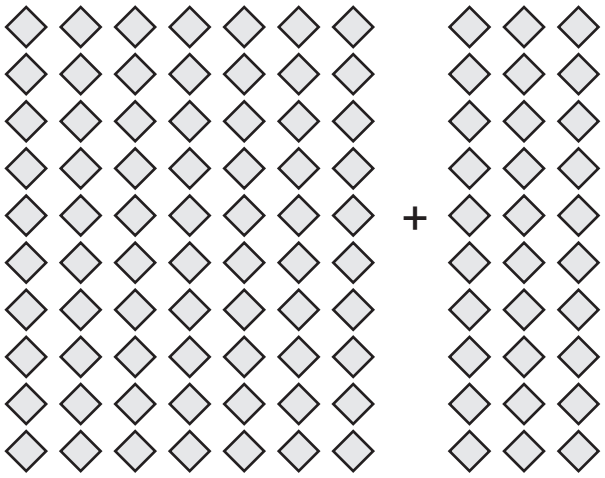

70 + 30 = _____

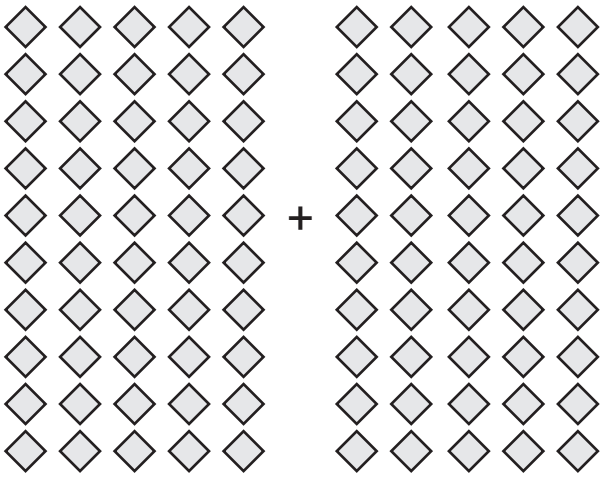

50 + 50 = _____

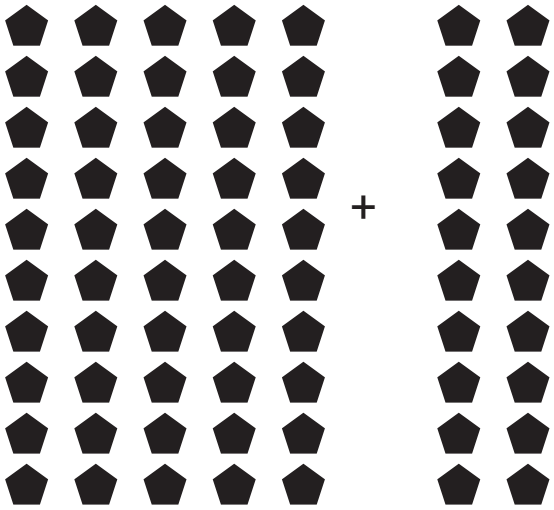

50 + 20 = _____

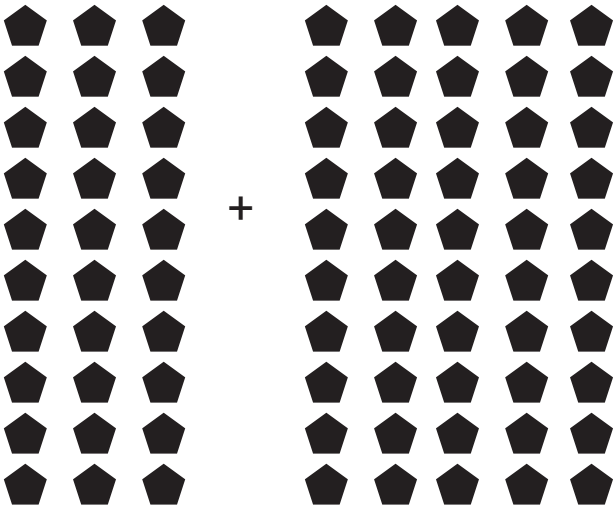

30 + 50 = _____