Identify the Number of Sides of a Polygon

Count the sides of each polygon.

Number of sides = _____

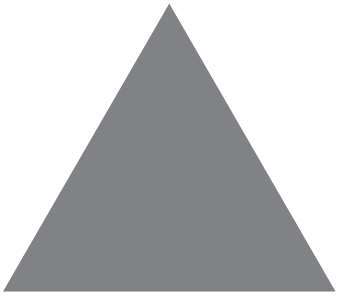

Number of sides = _____

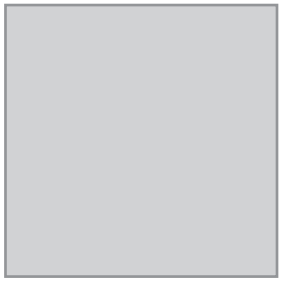

Number of sides = _____

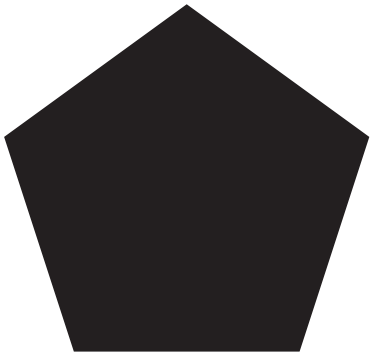

Number of sides = _____

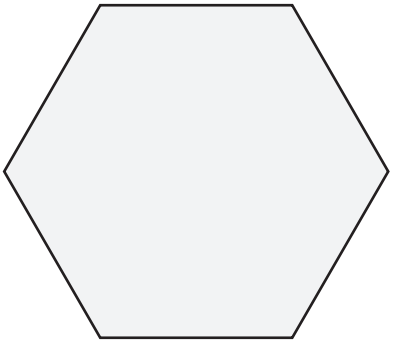

Identify the Number of Sides of a Polygon

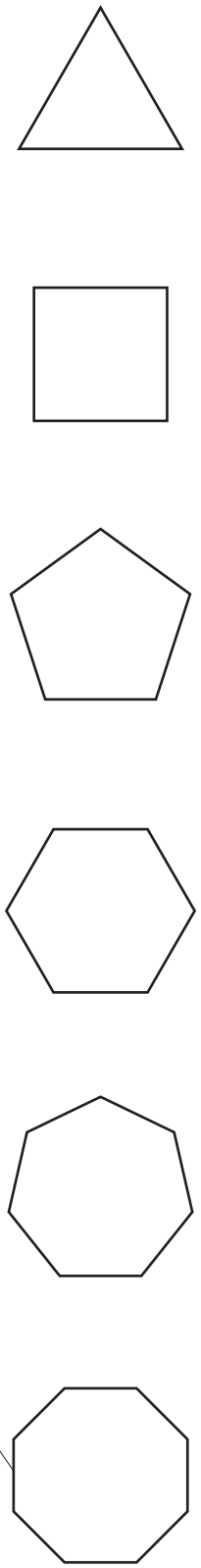

Match each shape to its number of sides.

8

5

7

4

6

3

Identify the Number of Sides of a Polygon

Count the sides of each polygon.

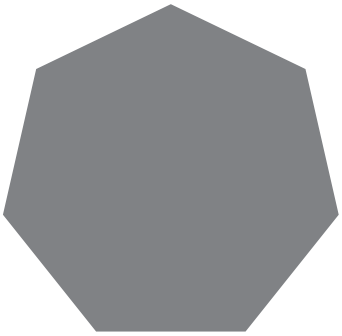

Number of sides = _____

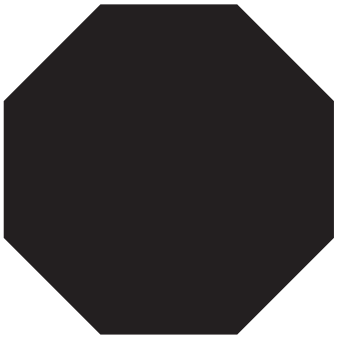

Number of sides = _____

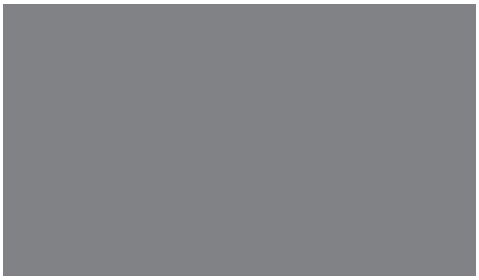

Number of sides = _____

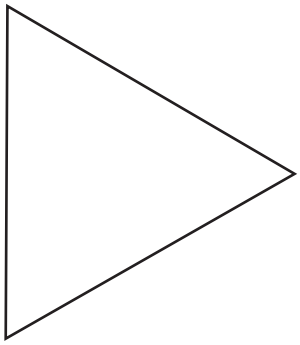

Number of sides = _____